Ancient Egyptians: Geography

Worksheet 1A

Name: _____ **Date:** _____

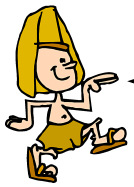

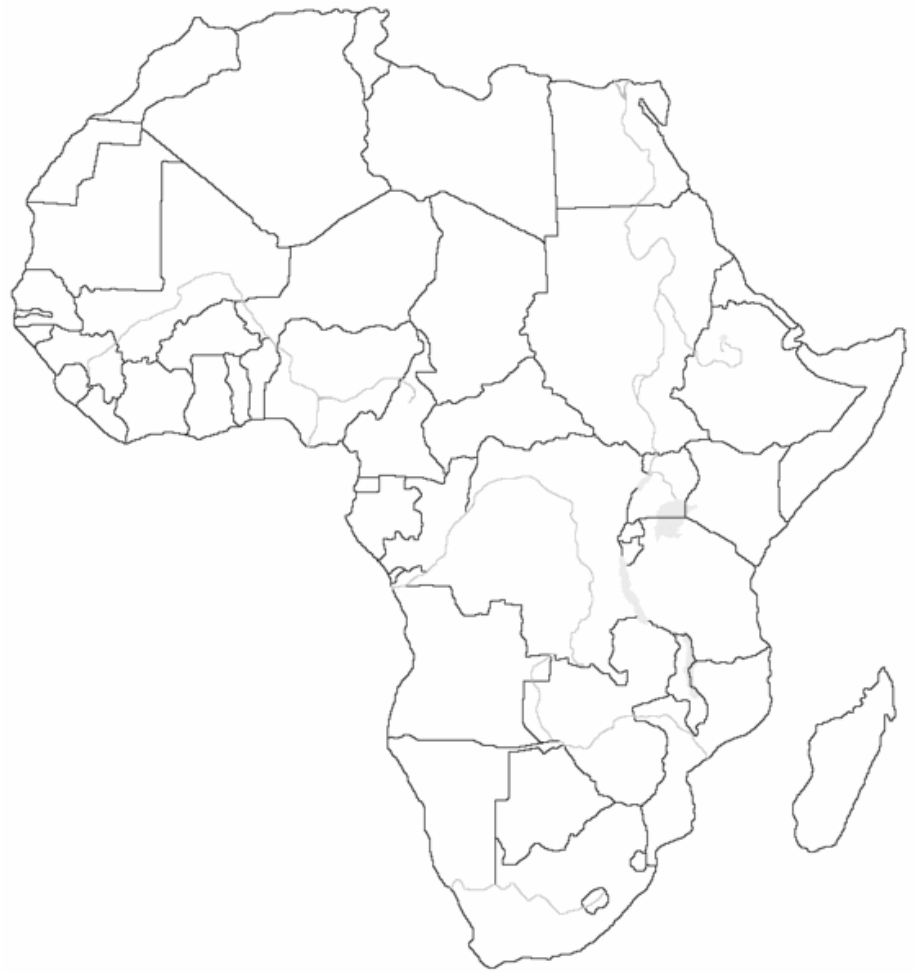

Can you find and colour in Egypt on the map of Africa below? When you have done that, use the words to fill in the gaps in the sentences about Egypt.

Egypt is a country in the continent of _____. The capital city is _____. The most famous river in Egypt is called the _____. Egypt is surrounded by three countries: Israel, Libya and _____. It is also surrounded by two seas: the Mediterranean Sea and the _____.

Word Bank	Red Sea	Sudan
Africa	Cairo	Nile

Copyright © PlanBee Resources Ltd 2016

Ancient Egyptians: Geography

Worksheet 1B

Name: _____ **Date:** _____

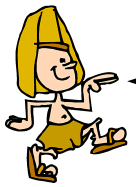

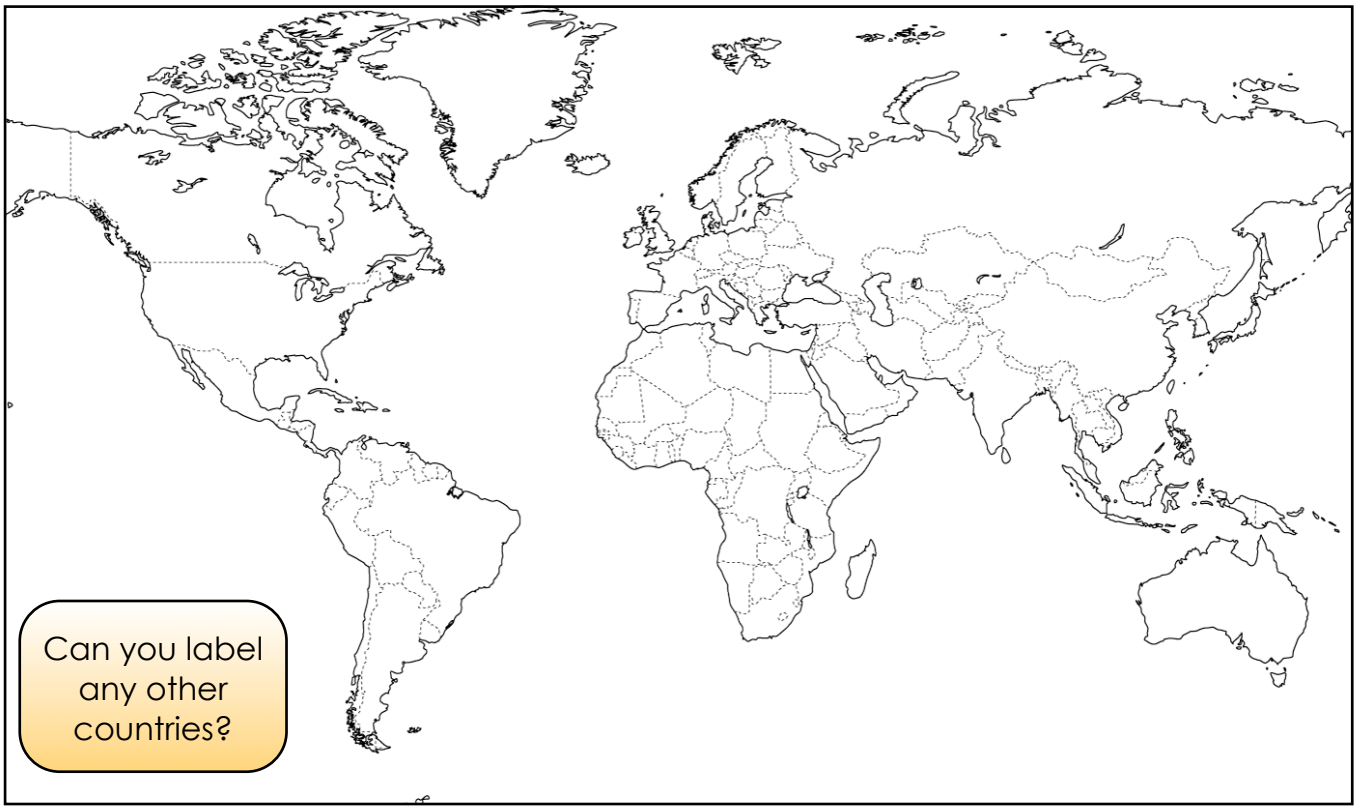

Can you find and label Egypt on the world map below? When you have done that, use the words to fill in the gaps in the sentences about Egypt.

Can you label any other countries?

Egypt is a _____ in the continent of _____. Its capital city is _____. The most famous river in Egypt is called the _____. Egypt shares borders with three other countries. These countries are _____, _____ and _____. It is also surrounded by two seas: the _____ Sea and the _____ Sea. Egypt has an area of around 385,229 square _____. Most people who live in Egypt live near the river because the rest of the land is _____.

Word Bank					
Israel	country	Cairo	Africa	Nile	miles
	Red	desert	Sudan	Libya	Mediterranean

Copyright © PlanBee Resources Ltd 2016

Name: _____ Date: _____

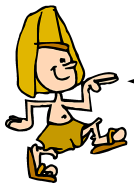

Draw a map of Egypt in the box below. See if you can label the River Nile, Cairo, Alexandria, Luxor and any other cities or features you know of.

Map of Egypt

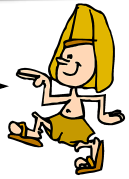

In your own words, explain where Egypt is, what it is like and any other facts you know about this country...

Copyright © PlanBee Resources Ltd 2016

Which continent is Egypt in?

Answer: Africa

What is the name of the main river in Egypt?

Answer: The River Nile

Is Egypt a continent, a country or a city?

Answer: A country

Which country sits to the west of Egypt?

Answer: Libya

Which country sits to the south of Egypt?

Answer: Sudan

Which country sits to the east of Egypt?

Answer: Israel

What is the capital city of Egypt?

Answer: Cairo

Which sea lies to the north of Egypt?

Answer: The Mediterranean Sea

Which sea lies to the east of Egypt?

Answer: The Red Sea

What is Egypt mostly made up of? Desert, farmland or mountains?

Answer: Desert

Which continent borders Egypt?

Answer: Asia

Is Egypt situated on the Tropic of Cancer, Tropic of Capricorn or the equator?

Answer: Tropic of Cancer

Copyright © PlanBee Resources Ltd 2016

Ancient Egyptians: Geography — Answers — Worksheet 1A

Name: _____ Date: _____

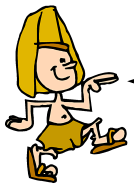

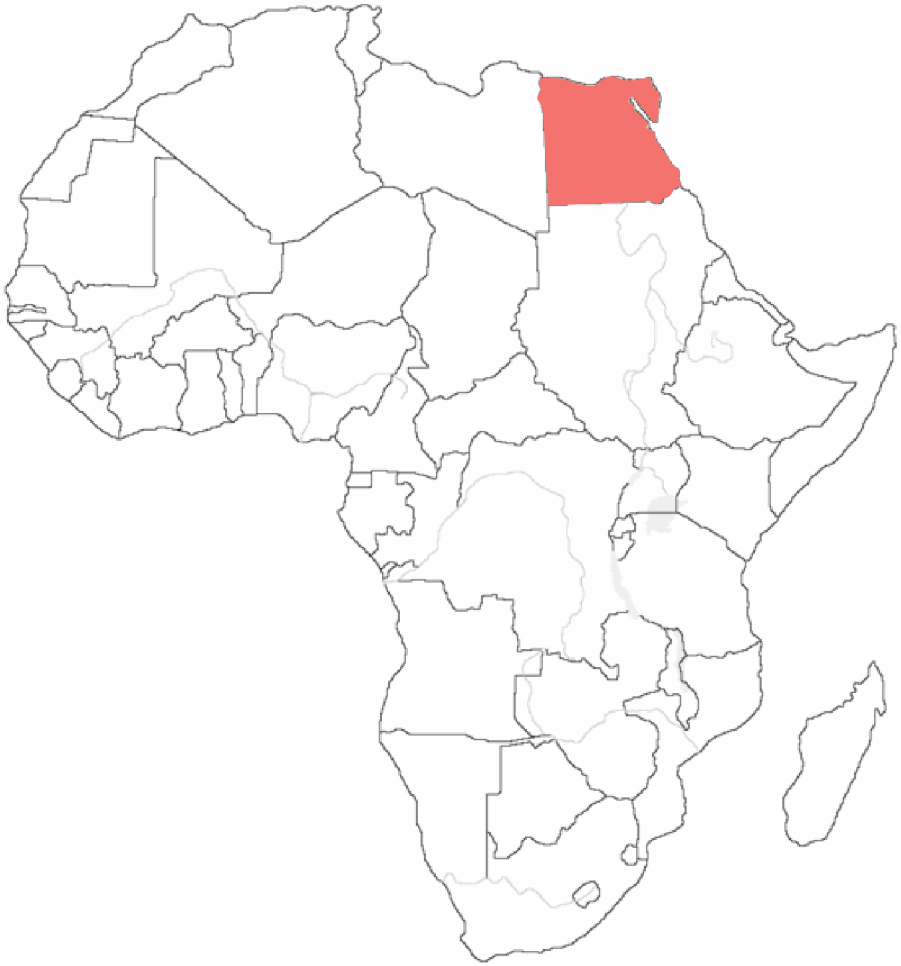

Can you find and colour in Egypt on the map of Africa below? When you have done that, use the words to fill in the gaps in the sentences about Egypt.

Egypt is a country in the continent of ___Africa___. The capital city is ___Cairo___. The most famous river in Egypt is called the ___Nile___. Egypt is surrounded by three countries: Israel, Libya and ___Sudan___. It is also surrounded by two seas: the Mediterranean Sea and the ___Red Sea___.

Word Bank	Red Sea	Sudan
Africa	Cairo	Nile

Copyright © PlanBee Resources Ltd 2016

Ancient Egyptians: Geography — Answers — Worksheet 1B

Name: _____ Date: _____

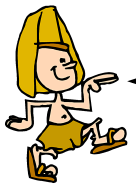

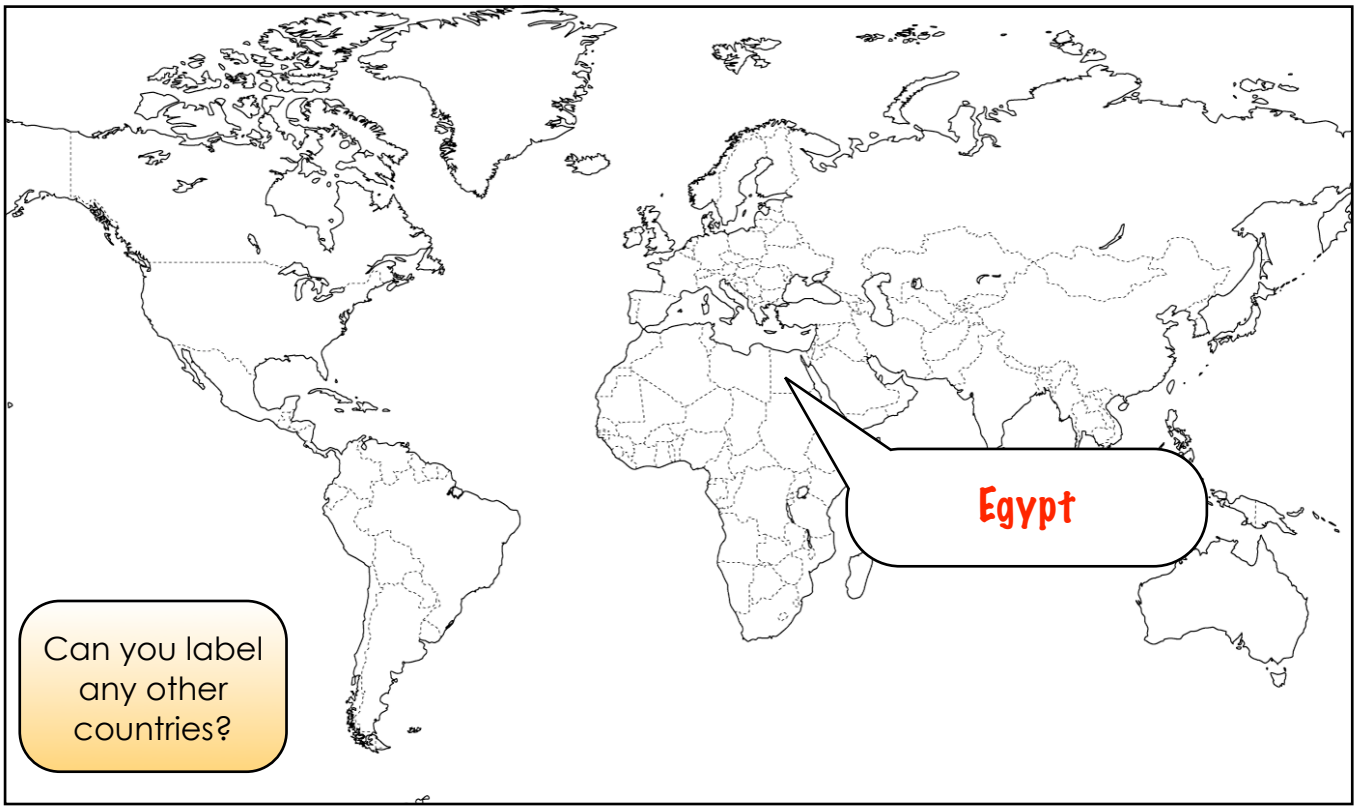

Can you find and label Egypt on the world map below? When you have done that, use the words to fill in the gaps in the sentences about Egypt.

Egypt is a ___country___ in the continent of ___Africa___. Its capital city is ___Cairo___. The most famous river in Egypt is called the ___Nile___. Egypt shares borders with three other countries. These countries are ___Libya___, ___Israel___ and ___Sudan___. It is also surrounded by two seas: the ___Mediterranean___ Sea and the ___Red___ Sea. Egypt has an area of around 385,229 square ___miles___. Most people who live in Egypt live near the river because the rest of the land is ___desert___.

Word Bank					
Israel	country	Cairo	Africa	Nile	miles
	Red	desert	Sudan	Libya	Mediterranean

Copyright © PlanBee Resources Ltd 2016