The Gingerbread Man Addition to 10

Write the answers in the circles. Then, write the number sentence on the line below.

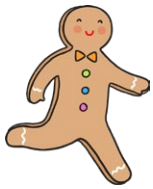 + 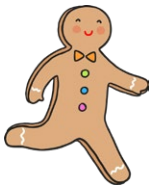 = ◯

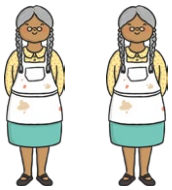 + 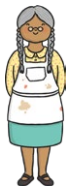 = ◯

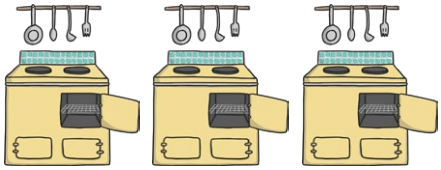 + 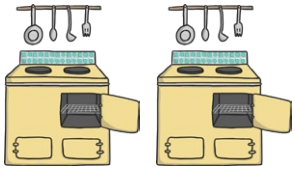 = ◯

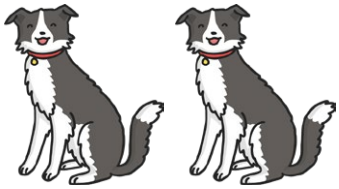 + 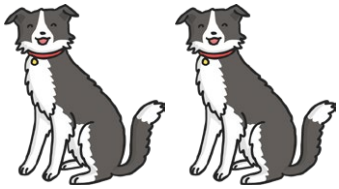 = ◯

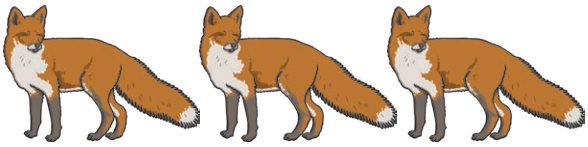 + 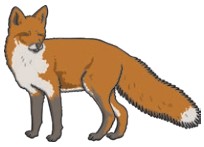 = ◯

The Gingerbread Man Addition to 10

Write the answers in the circles. Then, write the number sentence on the line below.

3 + 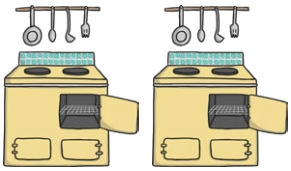 =

1 + 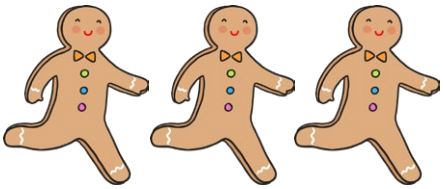 =

4 + 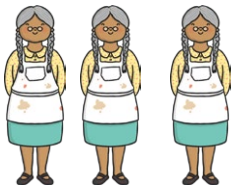 =

5 + 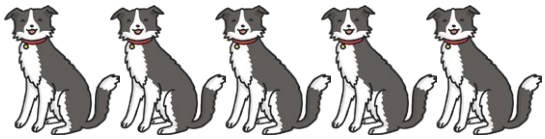 =

6 + 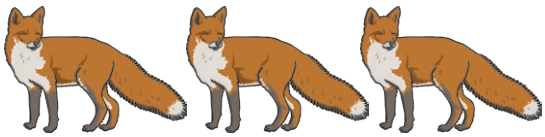 =

The Gingerbread Man Addition to 10

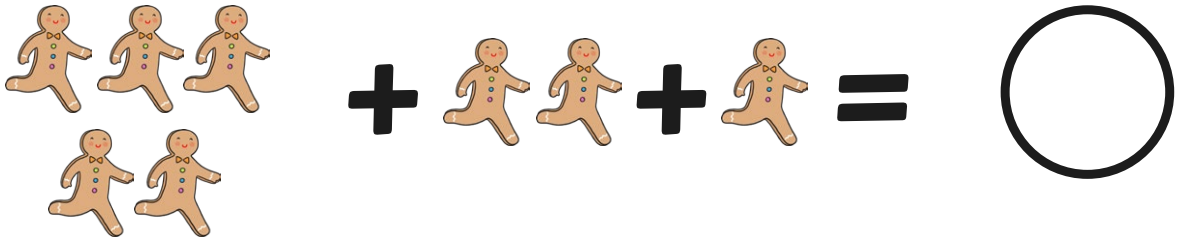

Write the answers in the circles. Then, write the number sentence on the line below.

_____

9 = ◯ + 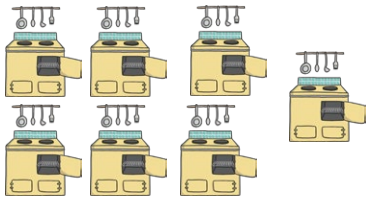

_____

◯ + 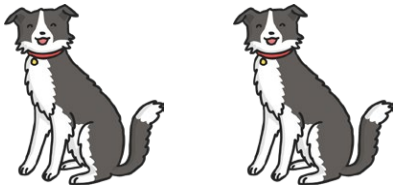 = 8

_____

10 = ◯ + 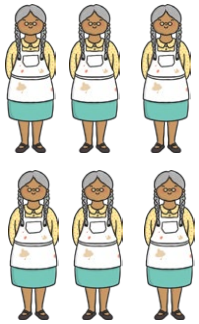

_____

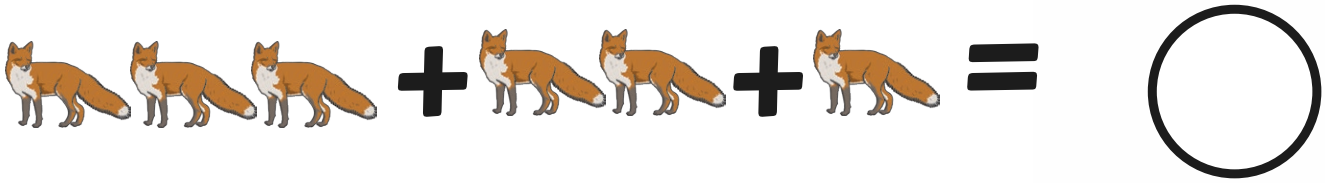

_____