# Domino halving

Use the dominoes to create a number sentence.
The first one has been done for you.

| | | |
|---|---|---|
| | | |
| Half of 2 is 1. | | |
| | | |
| | | |
| | | |
| | | |

© Primary Stars Education

# Halving shapes

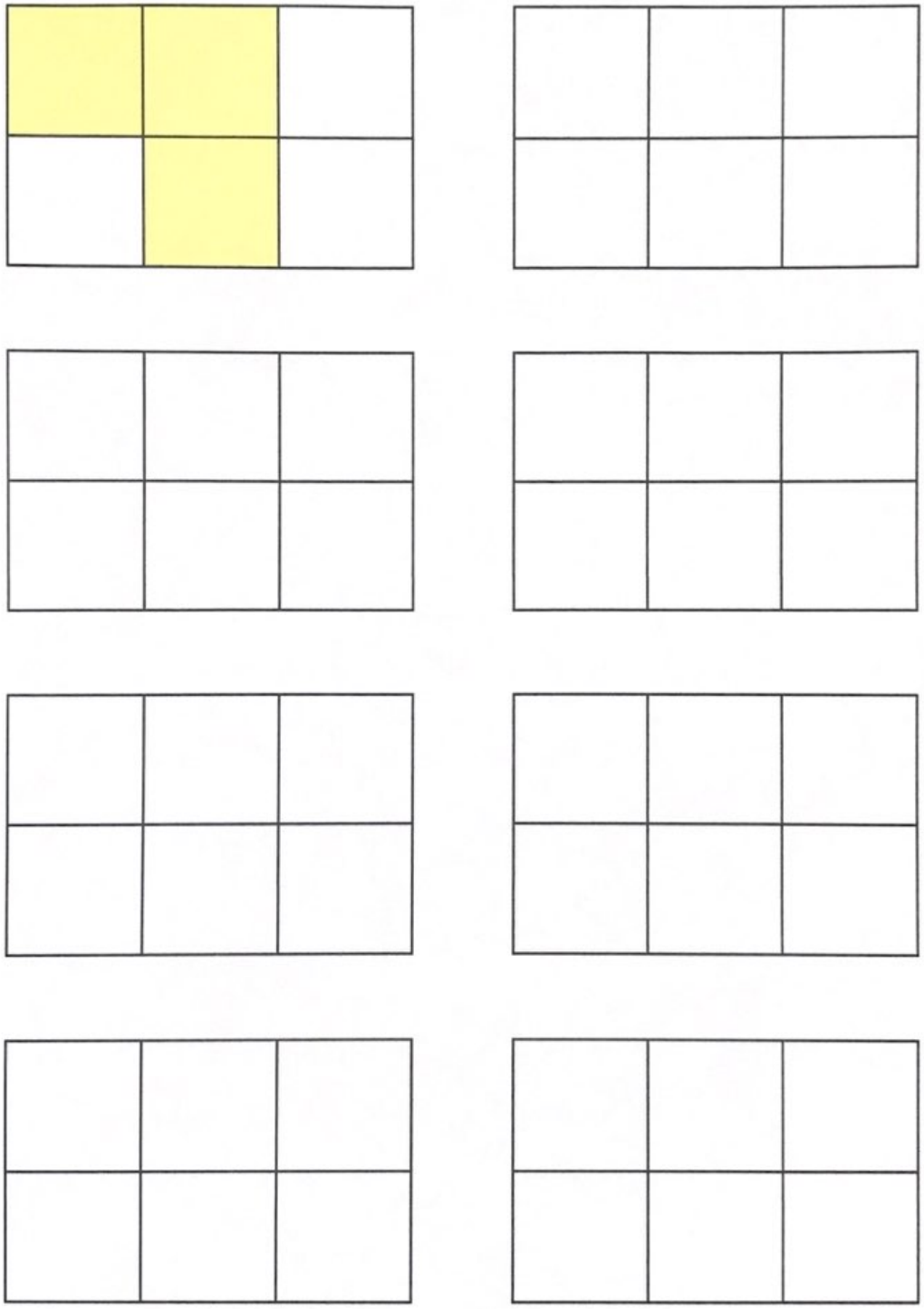

Show different ways of finding a half of the shapes below.
One has been completed for you.

© Primary Stars Education