Counting coins

1 Count the coins and write the amount shown.

a 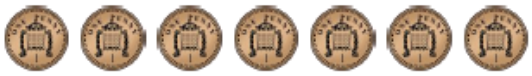 = _____ p

b 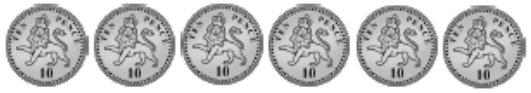 = _____ p

c 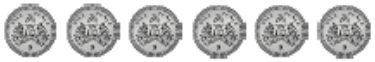 = _____ p

d 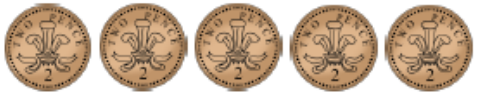 = _____ p

e 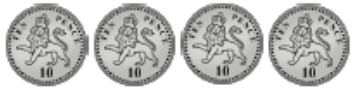 = _____ p

f _____ p = 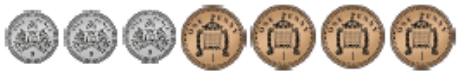

g _____ p = 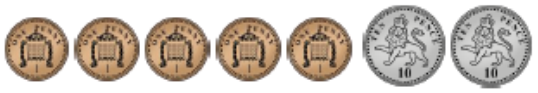

h _____ p = 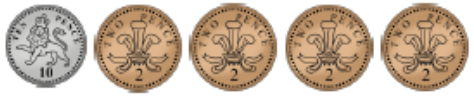

i _____ p = 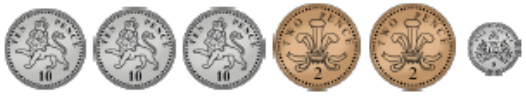

j _____ p = 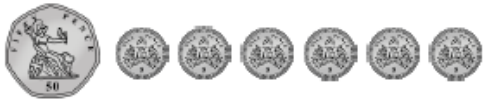

Counting coins ★★☆

1 Draw money in each of the piggy banks to show the amounts.

a 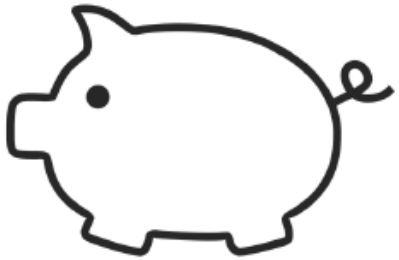	b 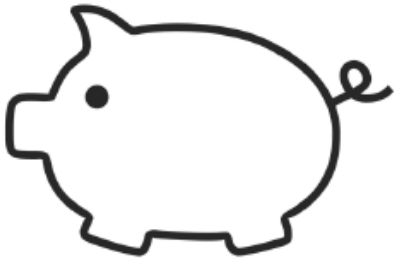
42p	18p
c 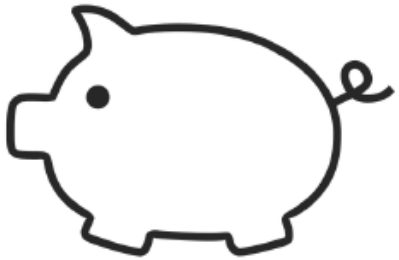	d 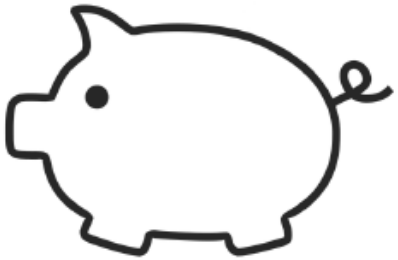
60p	72p
e 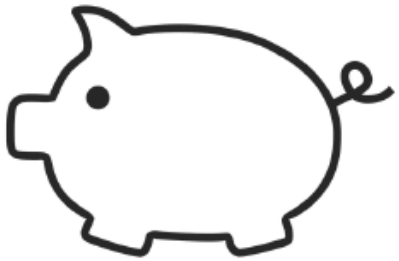	f 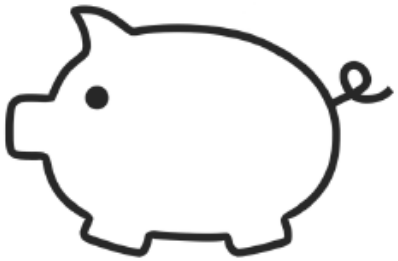
37p	95p
g 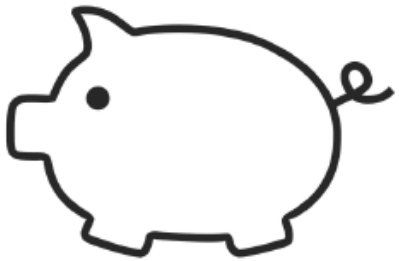	h 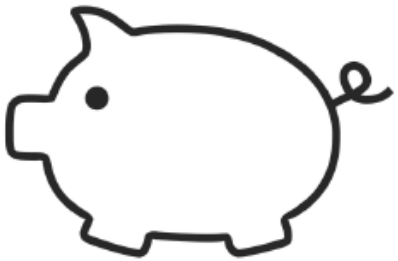
80p	77p

© Primary Stars Education